Crack the Code — Area of a Sector

A	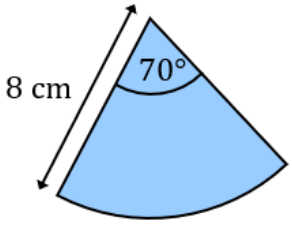	39.1	**B** 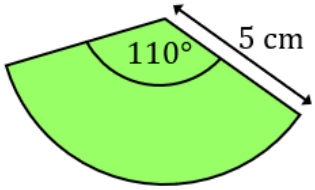	24.0
C	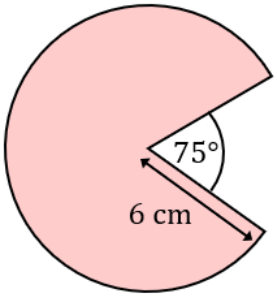	89.5	**D** 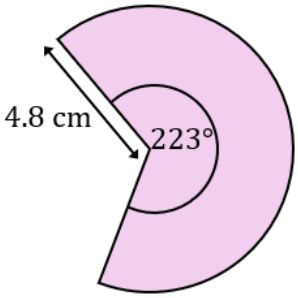	44.8
E	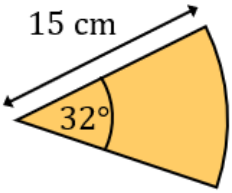	62.8	**F** 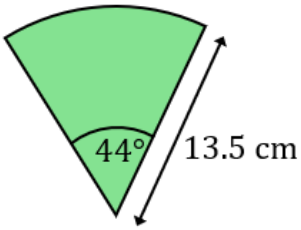	70.0
G	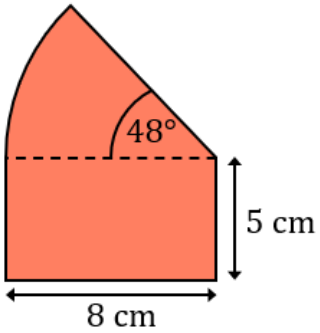	66.8	**H** 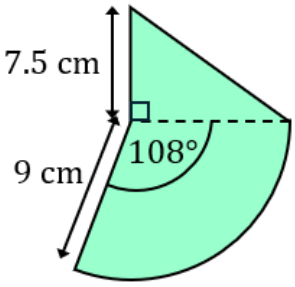	110.0
I	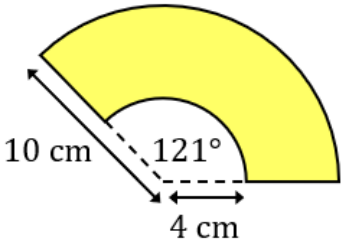	88.7	**J** 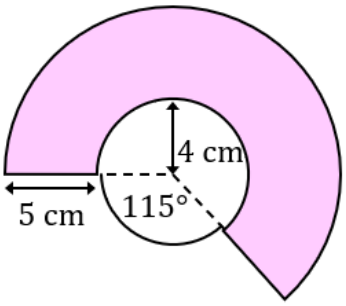	139.0

Find the area of each shape in cm^2 to 1 decimal place. To get the three-digit code, add all your answers together and round to the nearest integer. 734.7 → 735