ANGLE AT THE CENTRE PRACTICE GRID

Find the missing angles.

(a)

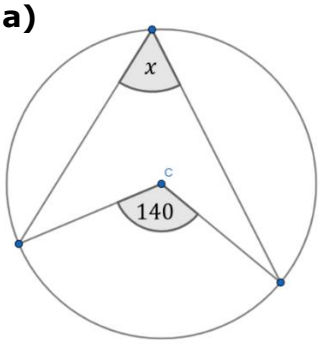

(b)

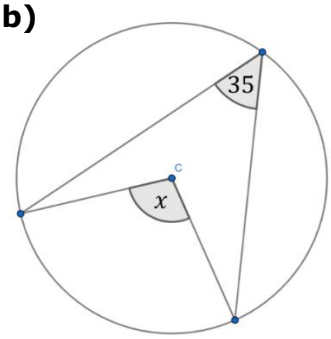

(c)

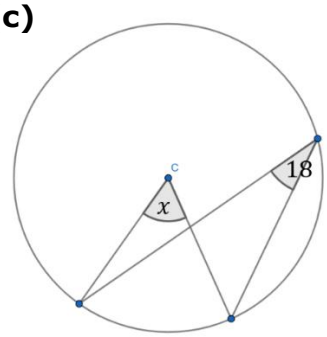

(d)

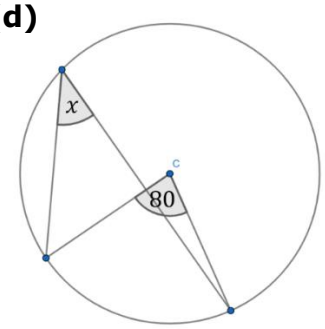

(e)

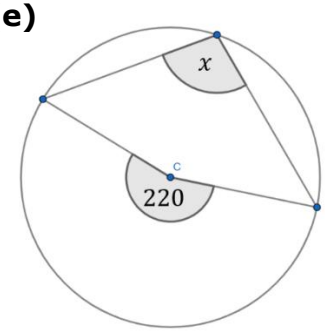

(f)

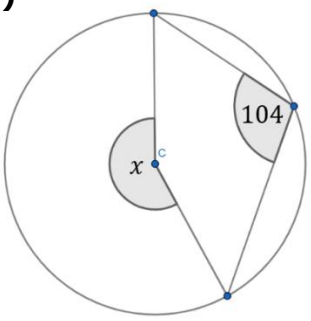

(g)

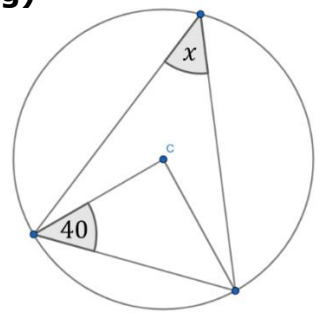

(h)

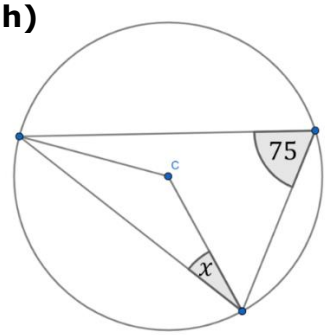

(i)

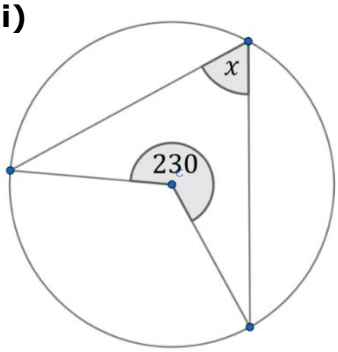

(j)

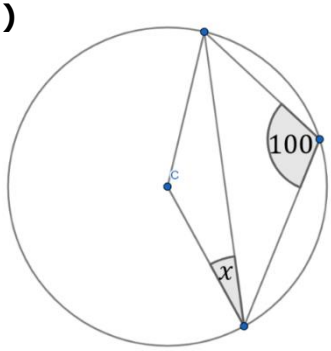