Fill In The Blanks...

Finding Angles Using Trigonometry

Labelled diagram	Choose ratio	Substitute into formula	Rearrange formula	Answer (1dp)
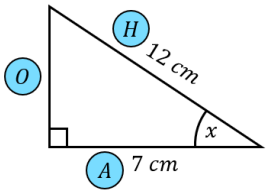	cos	$\cos x = \frac{7}{12}$	$x = \cos^{-1}\left(\frac{7}{12}\right)$	
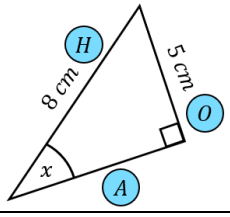	sin			
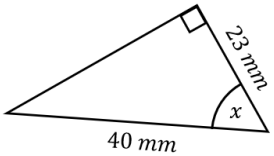				
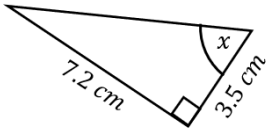				
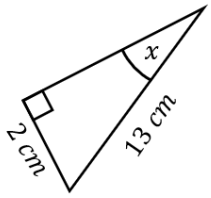				
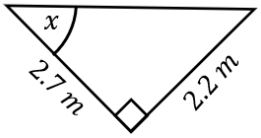				
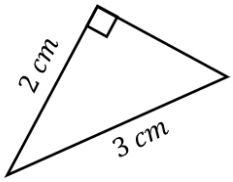		$\cos x = \frac{2}{3}$		
			$x = \tan^{-1}\left(\frac{15}{11}\right)$	