Volume of a Pyramid

Find the volume of each of these pyramids.

(a)

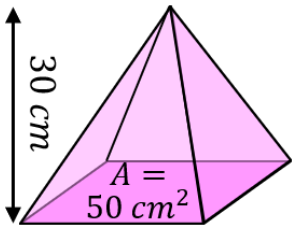

(b)

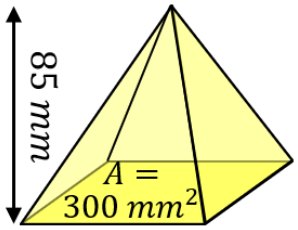

Find the volume of each of these square-based pyramids.

(a)

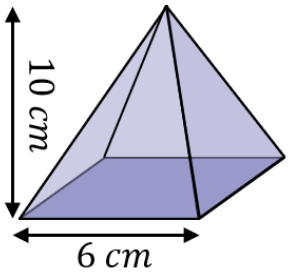

(b)

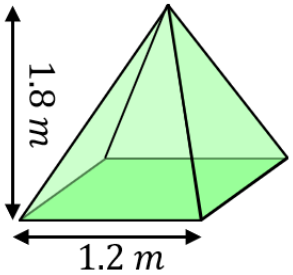

Find the volumes of each of these pyramids.

(a)

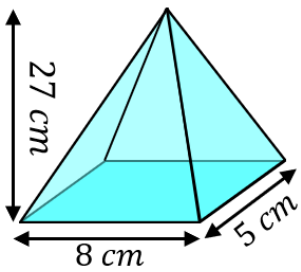

(b)

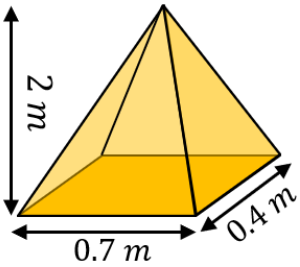

Find the missing measurements from each of these pyramids when given their volumes.

(a)

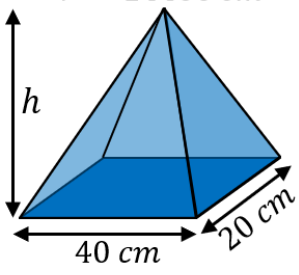

$V = 14400\ cm^3$

(b)

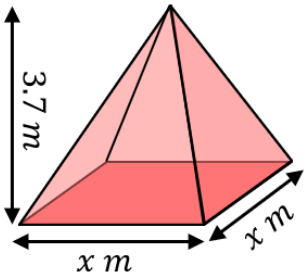

$V = 0.111\ m^3$

Volume of a Pyramid

Find the volume of each of these pyramids.

(a)

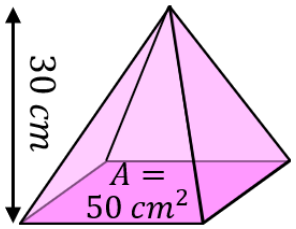

(b)

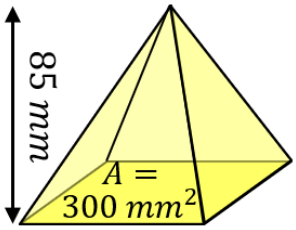

Find the volume of each of these square-based pyramids.

(a)

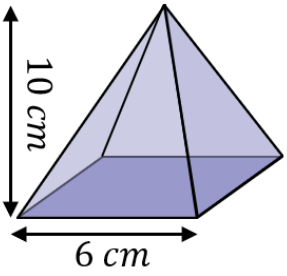

(b)

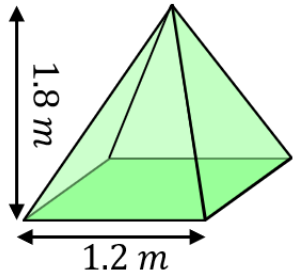

Find the volumes of each of these pyramids.

(a)

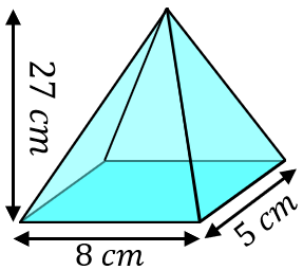

(b)

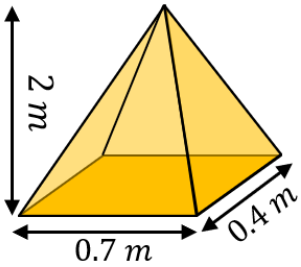

Find the missing measurements from each of these pyramids when given their volumes.

(a)

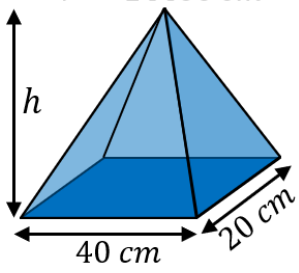

$V = 14400\ cm^3$

(b)

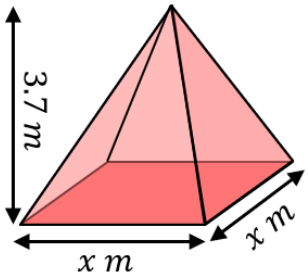

$V = 0.111\ m^3$